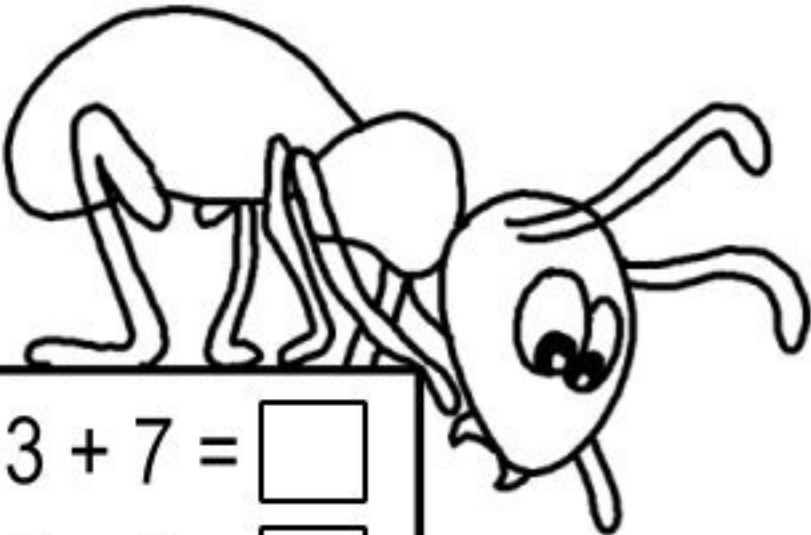


Name: _____

Addition up to 10

Add the numbers, and write the answer in the box.



$3 + 7 = \square$

$2 + 6 = \square$

$4 + 5 = \square$

$3 + 4 = \square$

$4 + 4 = \square$

$5 + 2 = \square$


$8 + 1 = \square$

$7 + 3 = \square$

Name: _____

Addition up to 10

Add the numbers, and write the answer in the box.



$9 + 1 = \square$

$5 + 1 = \square$

$7 + 2 = \square$

$2 + 6 = \square$

$1 + 7 = \square$

$4 + 3 = \square$

$4 + 2 = \square$

$5 + 4 = \square$

Name: _____

Addition up to 10

Add the numbers, and write the answer in the box.

$2 + 8 = \square$

$4 + 5 = \square$

$3 + 3 = \square$


$6 + 3 = \square$

$2 + 6 = \square$

$7 + 3 = \square$

$5 + 1 = \square$

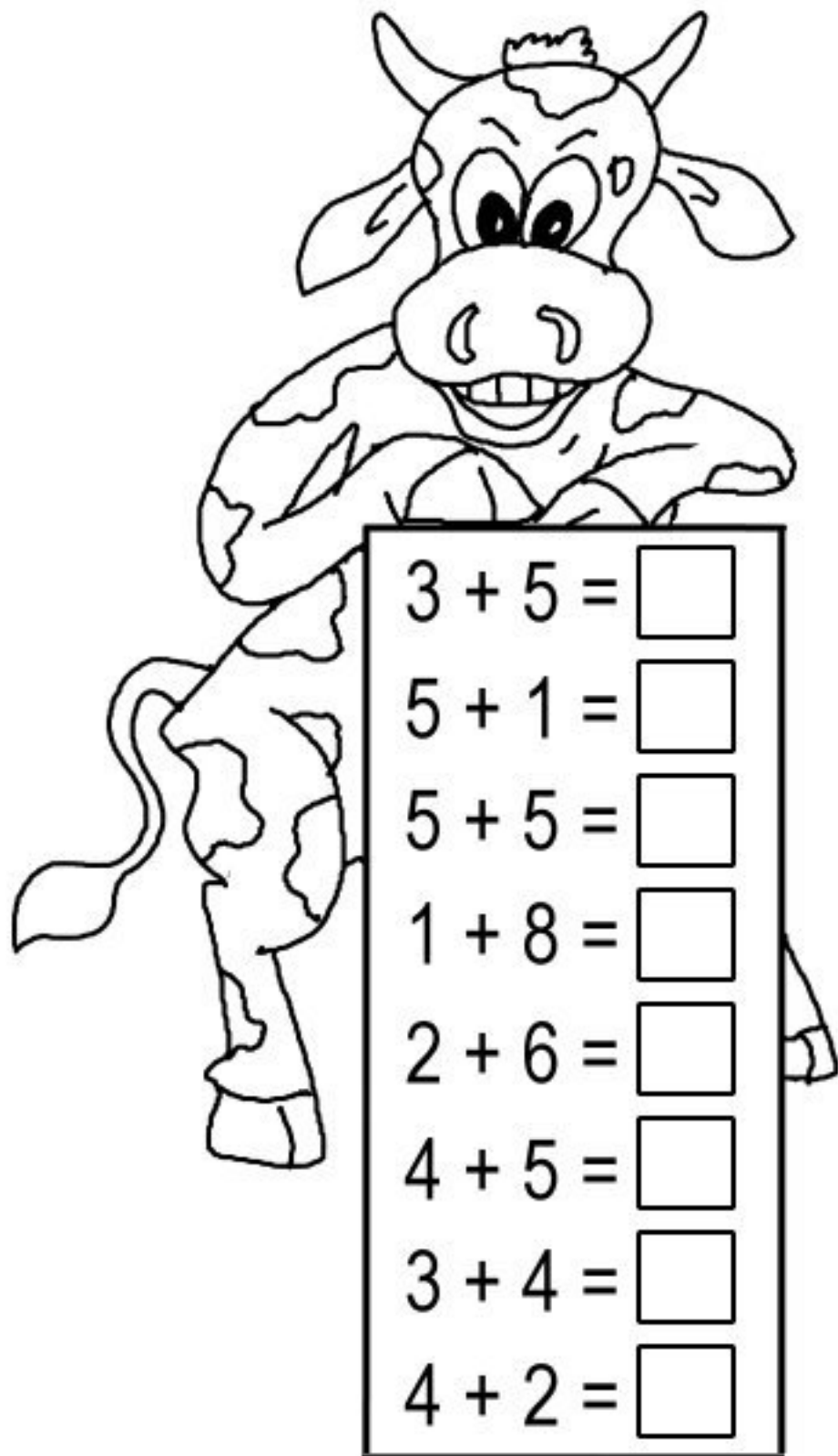
$3 + 4 = \square$



Name: _____

Addition up to 10

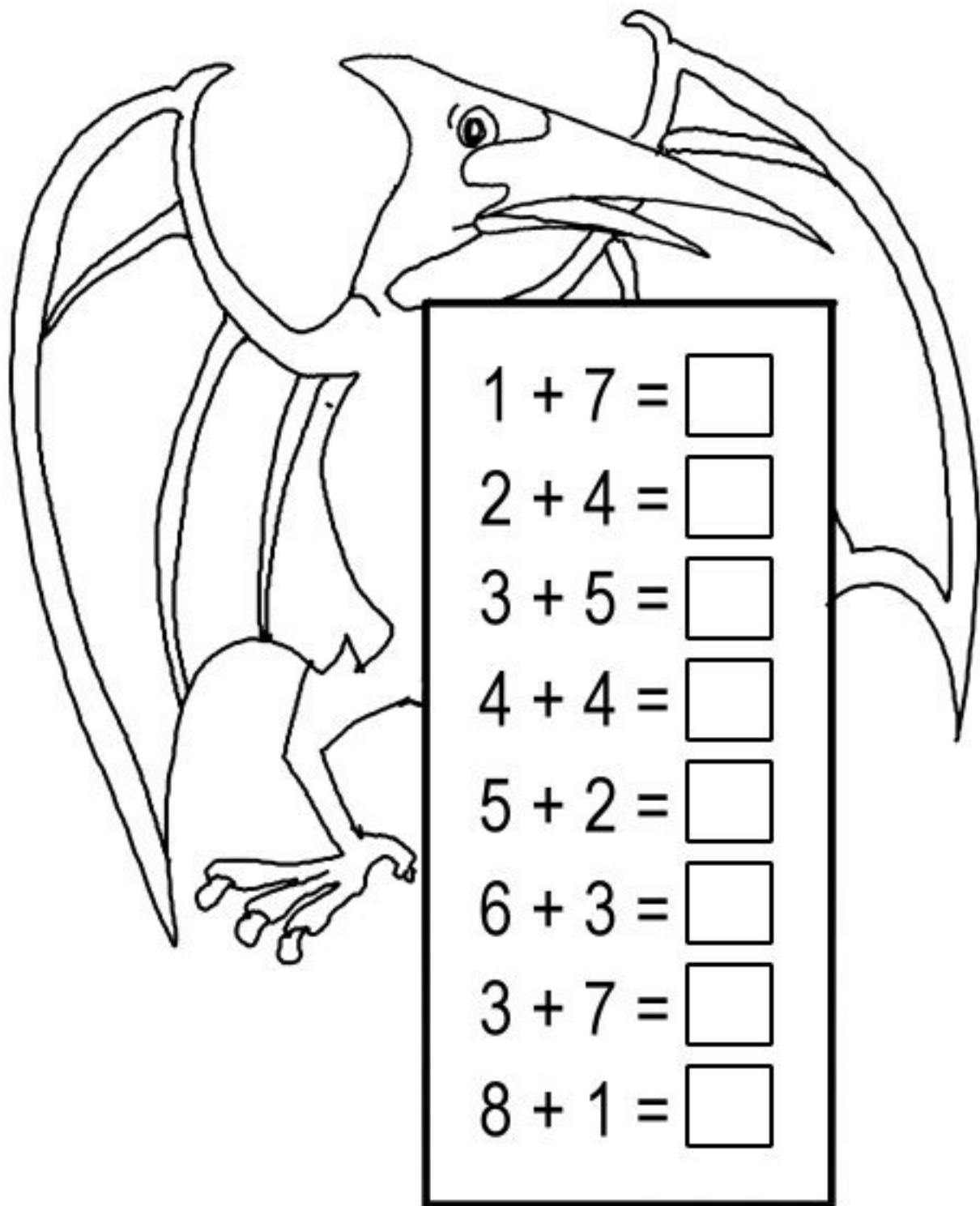
Add the numbers, and write the answer in the box.



Name: _____

Addition up to 10

Add the numbers, and write the answer in the box.



1 + 7 =

2 + 4 =

3 + 5 =

4 + 4 =

5 + 2 =

6 + 3 =


3 + 7 =

8 + 1 =

Name: _____

Addition up to 10

Add the numbers, and write the answer in the box.



6 + 4 =

3 + 6 =

4 + 3 =

2 + 6 =

1 + 9 =

3 + 4 =


2 + 7 =

1 + 6 =

Name: _____

Addition up to 10

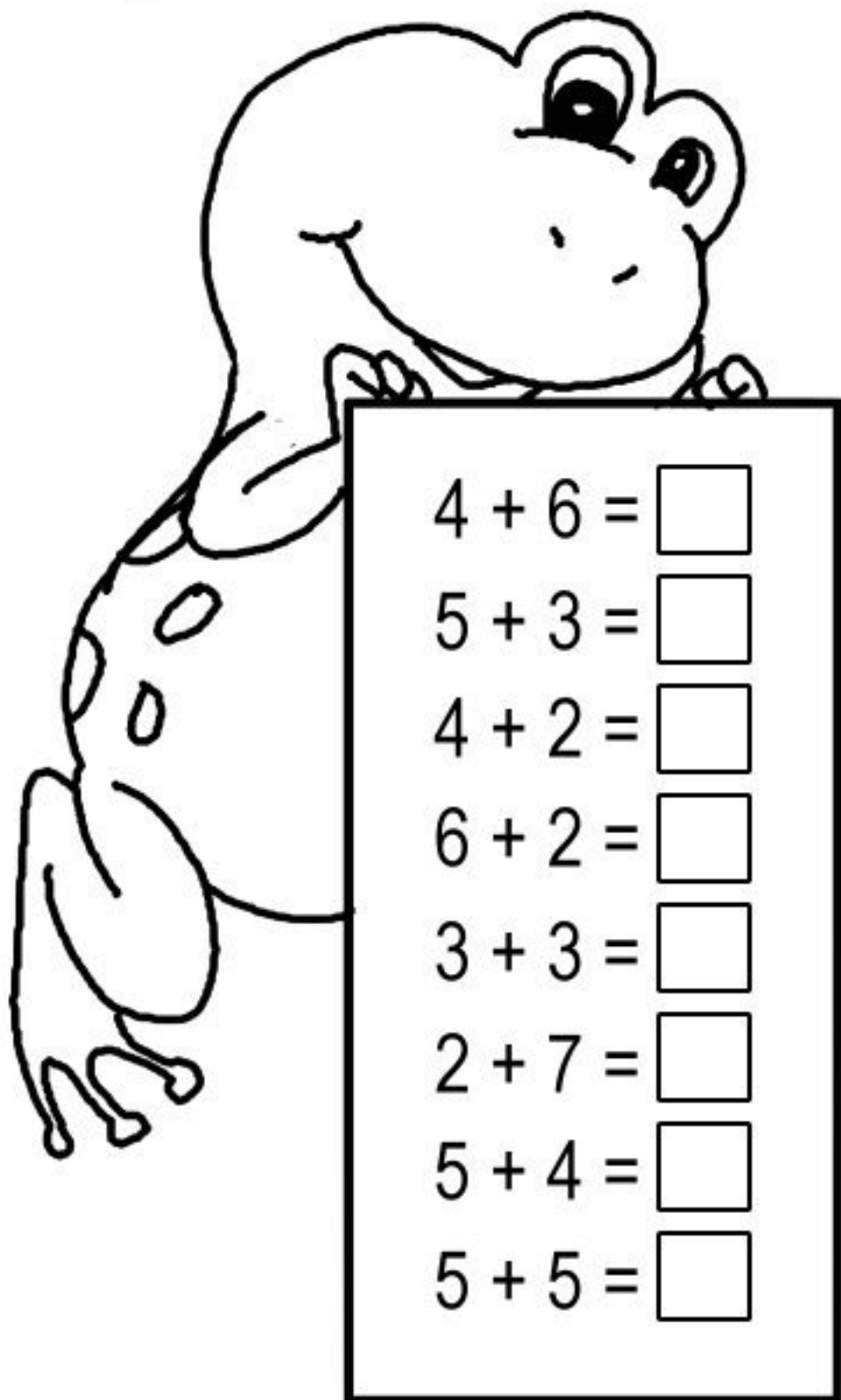
Add the numbers, and write the answer in the box.



Name: _____

Addition up to 10

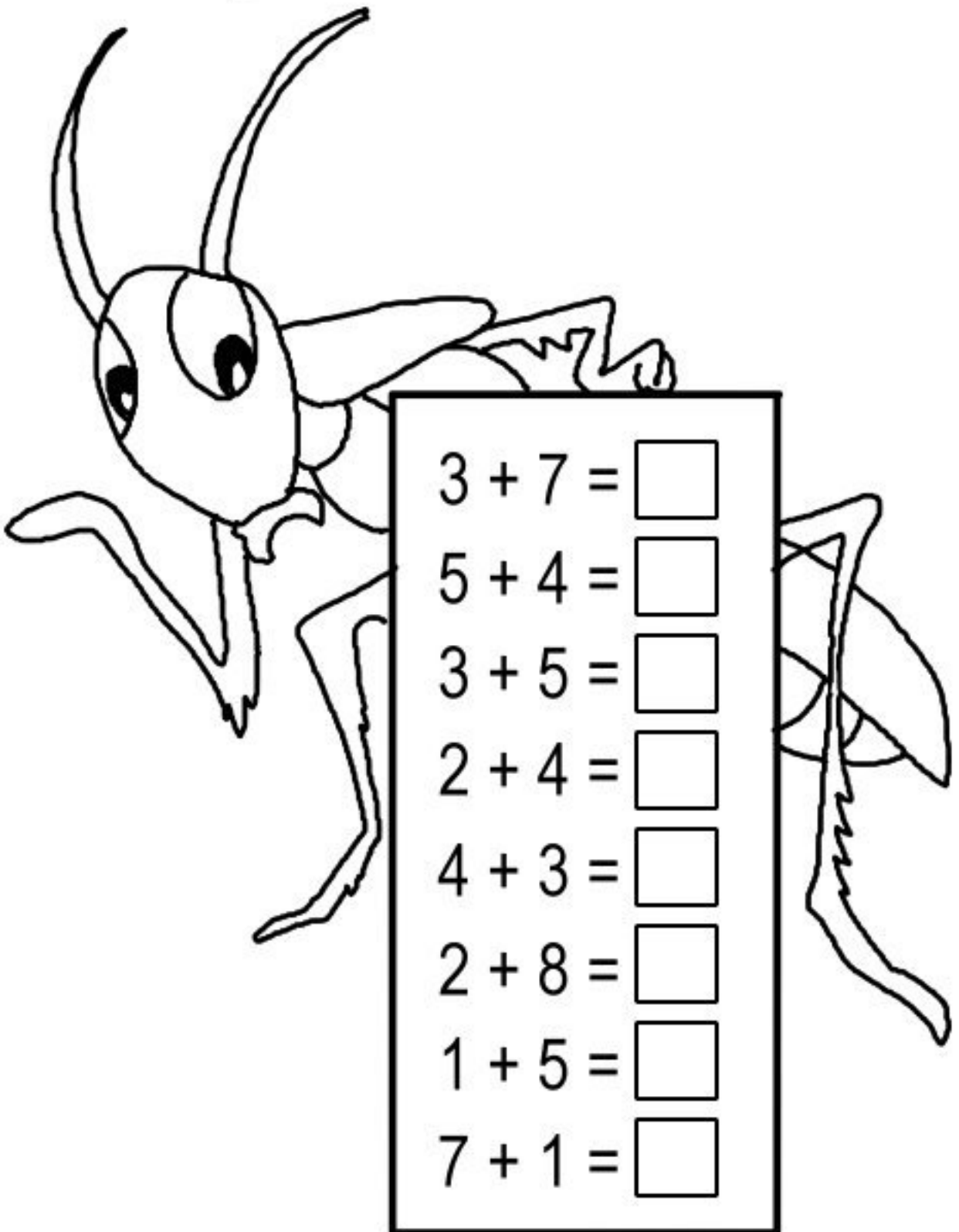
Add the numbers, and write the answer in the box.



Name: _____

Addition up to 10


Add the numbers, and write the answer in the box.



Name: _____

Addition up to 10

Add the numbers, and write the answer in the box.



6 + 3 =

2 + 5 =

1 + 8 =

3 + 4 =

2 + 6 =

5 + 3 =

4 + 4 =

2 + 7 =